# The Three Little Pigs Comparing Numbers

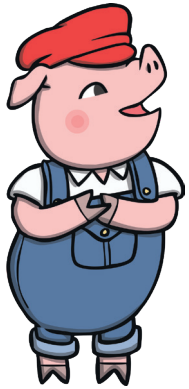

Which pig has **more** tools? Circle it.

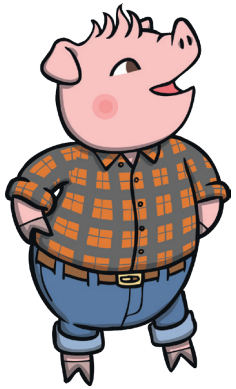

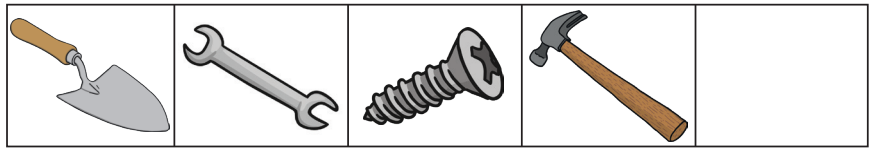

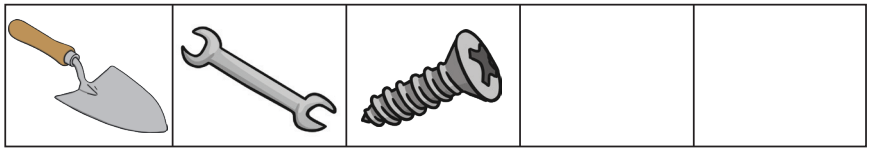

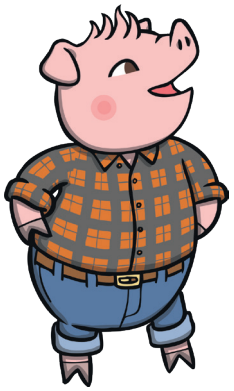

Which pig has **fewer** building materials? Circle it.

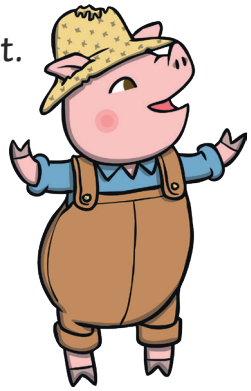

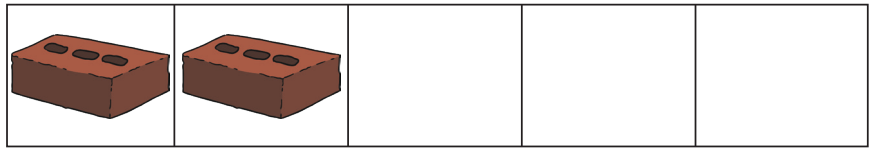

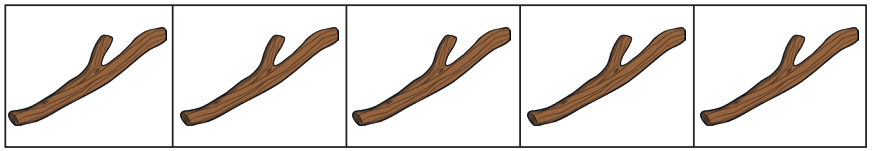

# The Three Little Pigs Comparing Numbers

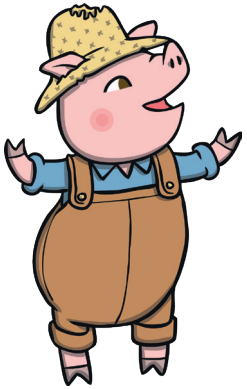

Draw some coins in the five-frame so the wolf has **fewer** coins than the pig.

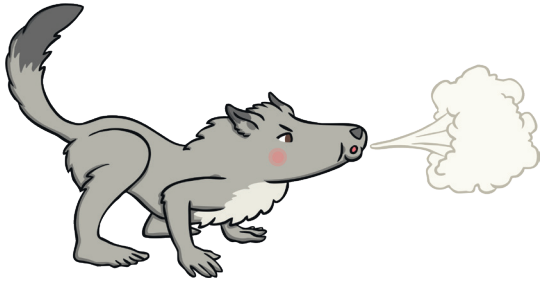

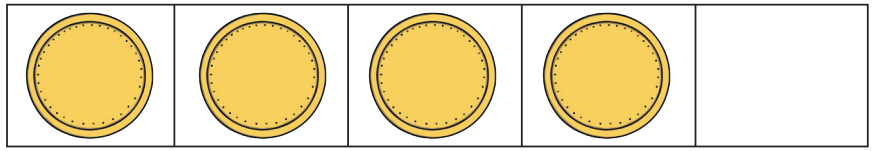

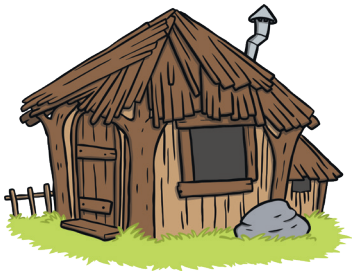

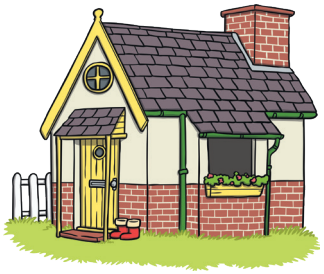

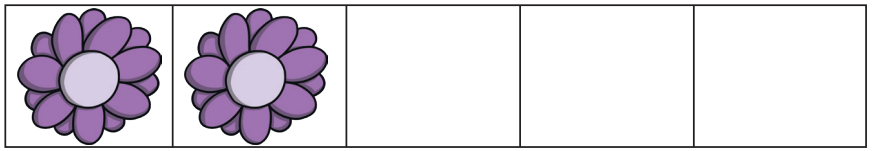

Draw some flowers in the five-frame so the stick house has the **same** number of flowers as the brick house.